Grade 1: Week 17 & 18 / Sitopa sa pili: Viki ya 17 ni 18

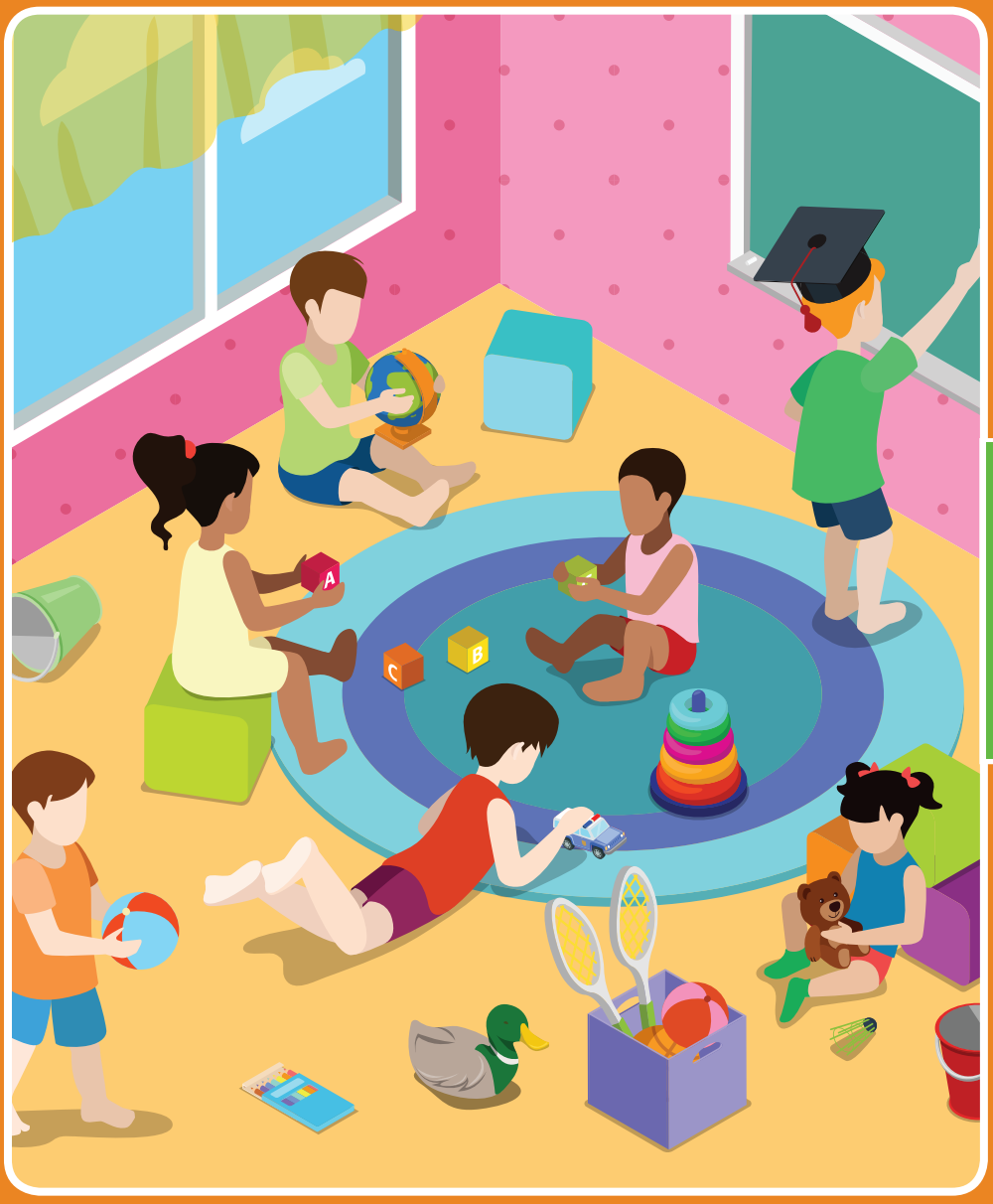

English / siLozi

My friends & Being safe/ Balikani baka ni bamwapabalelo

Ministry of Education, Arts and Culture

NAMIBIAN COMMUNITY TRUST

Capricorn Foundation

unicef for every child

My Zone ONLINE SCHOOL

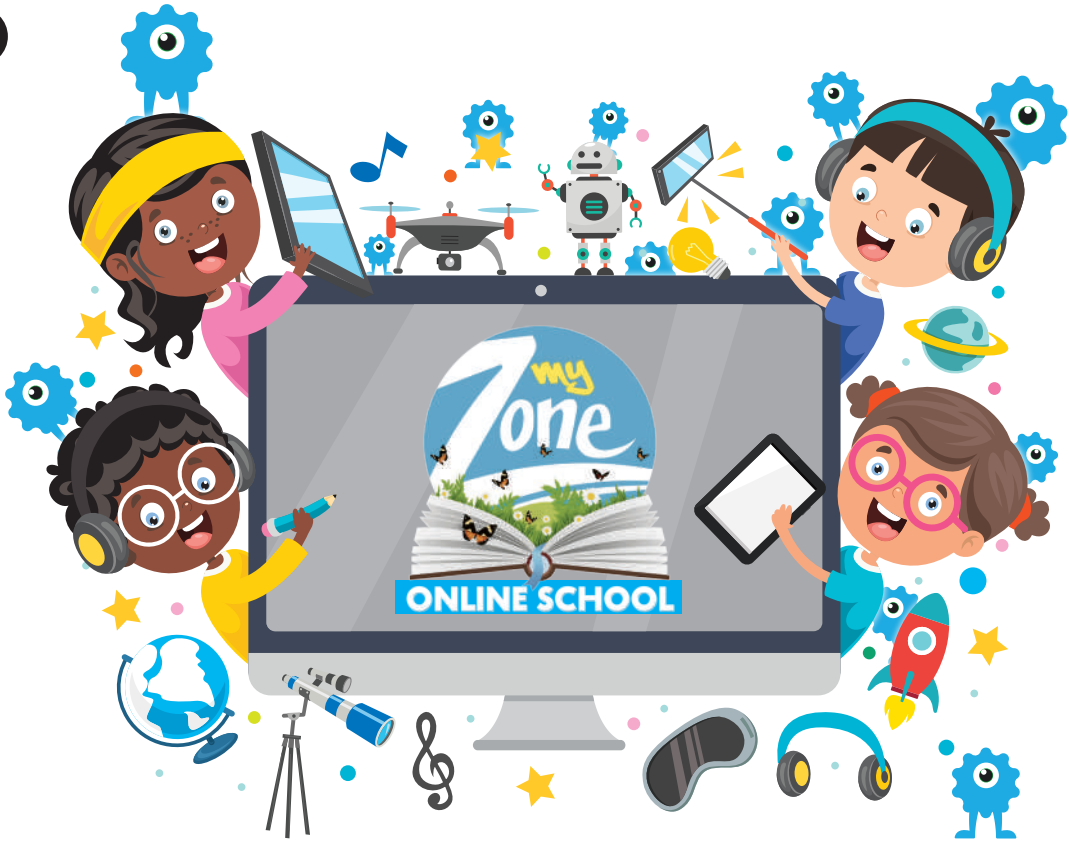

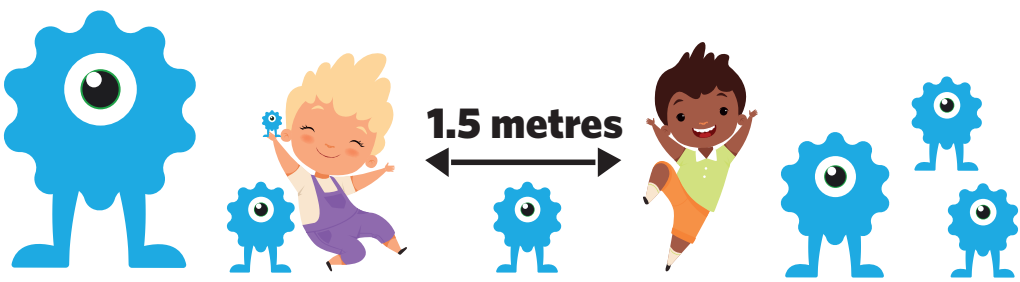

1	2	3	4	5

These numbers indicate which day you can complete each worksheet! But if you want to, you can work ahead and do the rest as well.

This publication is a collaboration between the Ministry of Education, Arts and Culture and Namibia Media Holdings. This publication is sponsored by the Ministry.

Copyright © Ministry of Education, Arts and Culture. All parts of this publication cannot be reproduced, stored in a retrieval system or transmitted in any form or by any means, electronic, mechanical, photocopying, recording or otherwise without prior permission of the Ministry of Education, Arts and Culture or the Publisher.

Production by: Namibia Media Holdings NMH NAMIBIA MEDIA HOLDINGS **Printing: Newsprint Namibia** newsprint NAMIBIA

The Ministry of Education, Arts and Culture
www.moe.gov.na

Sight words / Manzwi a pono

Read: no go can help

Trace it:

no no no

go go go

can can

help help

Write it:

Bala: awa zamaya nakona tuso

Utilese:

nee nee

zamaya

kona

tusa

Ñola:

Search the vocabulary words.

c	a	n	g	o
h	h	e	l	p
e	c	g	o	n
l	a	n	o	o
p	n	y	w	e

Utalime manzwi atata.

k	a	k	o	n	a
h	t	u	s	e	s
z	a	m	a	e	u
i	a	n	o	o	t
n	a	k	o	n	a

Copyright © Ministry of Education, Arts and Culture.
All rights reserved. No part of this specific publication may be reproduced without prior permission.

1

Sight words / Manzwi a pono

Read: good bad caring friends

Trace it:

good

bad

caring

friends

Write it:

Bala: bunde bumaswe kubabalela balikani

Utilese:

hande

bumaswe

kubabalelo

balikani

Ñola:

Unscramble the letters:

gincar dogo dba ndsfrie

Uñole hande manzwi amwatasi:

luñeo ndahe kulita oze

Copyright © Ministry of Education, Arts and Culture.
All rights reserved. No part of this specific publication may be reproduced without prior permission.

Number 17 / Linobolo

1

Colour in / Upende mwahala nombolo yeo

17

Make 17 dots on the dice / Uyeze madoti a 17

Clircle the word seventeen / Beya linzwi mashumi a nitotu supa mwa sikwenda

seventeen / mashumi a supa

fifteen / mashumi a ketalizoho

sixteen / mashumi ni a silezi

Trace / Utilese

17 17 17

seventeen

Write / Ñola

Colour in 17 triangles / Penda liñokololwa ze 17

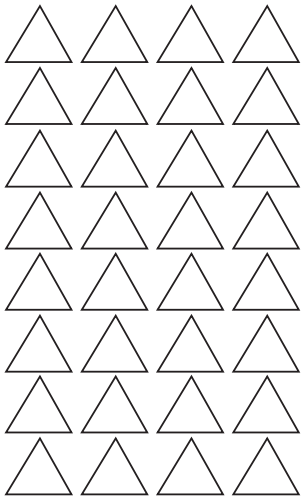

Colour in 17 blocks / Penda tuboloko totu 17

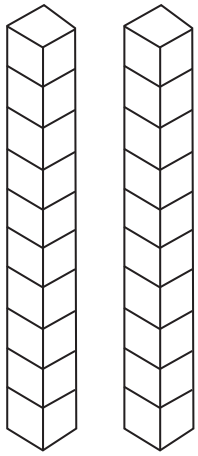

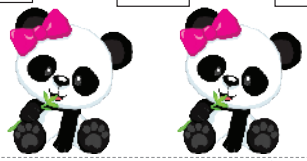

Colour in the number 17 / Penda nombolo ya 17

15	12	16	7	17
17		17		15

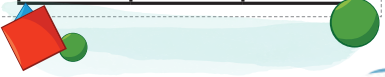

Before and after 17 / Sapili ni kasamulaho

	17	

Viki 17

Sitopa 1

Ministry of Education, Arts and Culture

Capricorn Foundation

Copyright © Ministry of Education, Arts and Culture.
All rights reserved. No part of this specific publication may be reproduced without prior permission.

ONLINE SCHOOL

English Activity

2

Viki 17

Sitopa 1

Phonics

Replace beginning sounds to form new words:

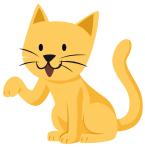

cat

..... at

..... at

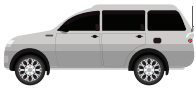

van

..... an

..... an

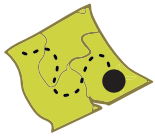

map

..... ap

..... ap

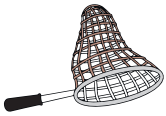

net

..... et

..... et

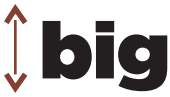

big

..... ig

..... ig

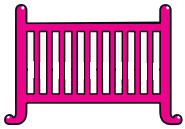

cot

..... ot

..... ot

Copyright © Ministry of Education, Arts and Culture.
All rights reserved. No part of this specific publication may be reproduced without prior permission.

2

Number bonds / Linombolo za kukopanya

Use the number line to help you solve the number bonds. /
Sebelisa mubamba wa linombolo kukutusa kutatulula linombolo za kukopanya

0 1 2 3 4 5 6 7 8 9 10 11 12 13 14 15 16 17 18 19 20

15 → 6, ☐	17 → ☐, 6	11 → 3, ☐	18 → ☐, 12
☐ → 17, 3	14 → 10, ☐	☐ → 9, 8	12 → ☐, 5
12 → 4, ☐	19 → ☐, 7	20 → ☐, 11	13 → 6, ☐
16 → 12, ☐	18 → 5, ☐	12 → ☐, 1	10 → ☐, 5
11 → 2, ☐	15 → ☐, 4	17 → 12, ☐	19 → ☐, 15

Copyright © Ministry of Education, Arts and Culture.
All rights reserved. No part of this specific publication may be reproduced without prior permission.

2

Problem Solving / Tatululo ya butata

1.

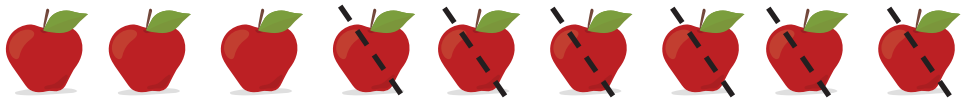

I have 9 appels. I eat 6 apples. How many apples are left?/
Nina ni maapule a 9. Nicile fateni 6. Kiamakai maapule asiyalezi?

___ - ___ = ___

2.

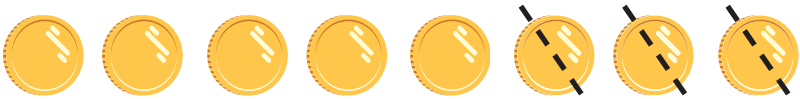

Sally has 8c. Tyger has 3c. What is the difference/
Monde una ni 8c. Mafale una ni 3c. kanti shutano kiifi?

___ - ___ = ___

3.

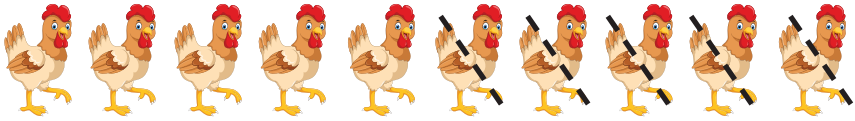

There are 10 chickens. 5 chicken ran away. How many chickens are left?/
Kuna ni likuhu ze 10. Likuhu ze 5 zi matile. Kizekai likuhu ze siezi?

___ - ___ = ___

4.

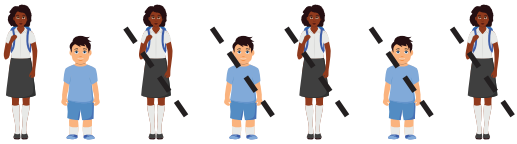

I see 7 people. 5 people walked away. How many people are left?/
Nibona batu ba 7. Ba 5 ikele baya. Kibabakai batu basebasiezi?

___ - ___ = ___

Viki 17

Sitopa 1

Copyright © Ministry of Education, Arts and Culture.
All rights reserved. No part of this specific publication may be reproduced without prior permission.

Revise Phonics / Makutelo a mulimo

Sounds: b, c, m, d, e, f, t, g, h. / Milumo: b, k, m, d, e, f, t, g, h.

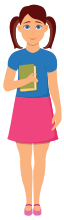

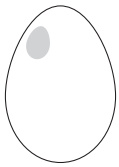

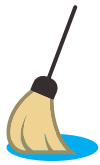

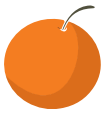

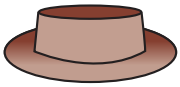

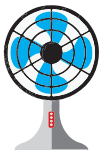

Fill in the beginning sound of the word:

Viki 17

Sitopa 1

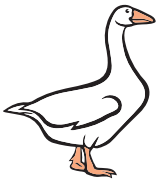

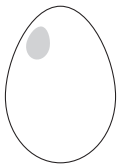

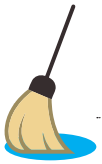

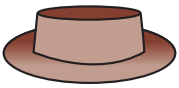

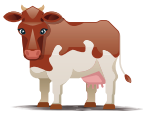

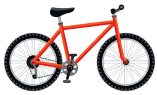

Tazeleza makalelo a mulimo ya manzwi.

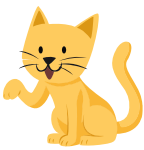

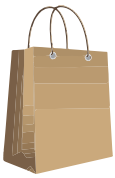

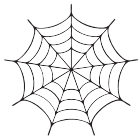

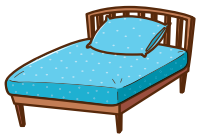

Fill in the last sound of the word: / Taleleza mafelelezo a manzwi a milumo:

Copyright © Ministry of Education, Arts and Culture.
All rights reserved. No part of this specific publication may be reproduced without prior permission.

3

Syllables / Mitai

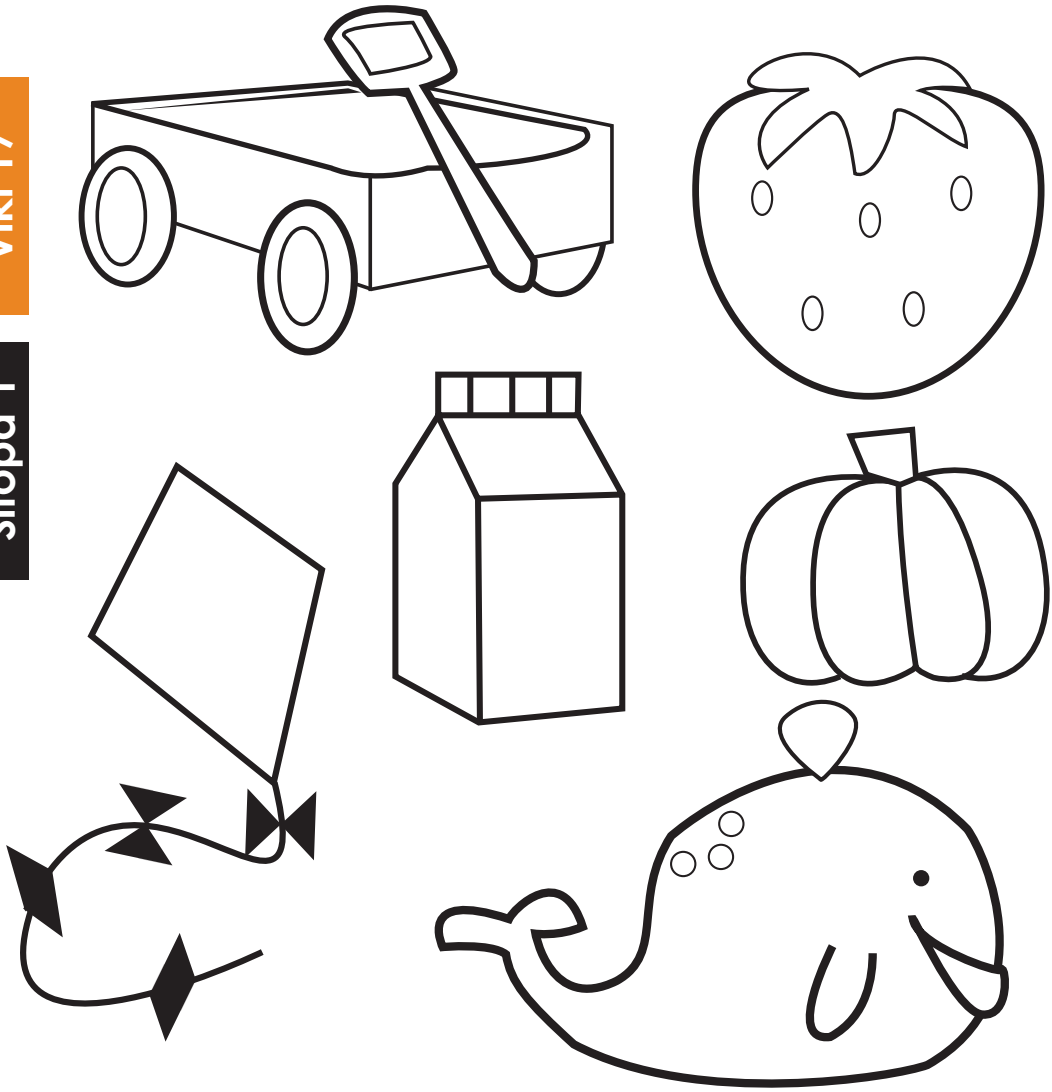

Clap the syllables. Use the code to colour the pictures. /
Sebelisa nombolo kupenda liswaniso

1 clap / kamba hañwi

2 clap / kamba habeli

3 claps / kamba halalu

3 claps / kamba halalu

Copyright © Ministry of Education, Arts and Culture.
All rights reserved. No part of this specific publication may be reproduced without prior permission.

Data Handling / Kubuluka mañusa

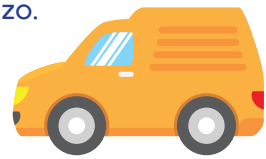

How do you get to school? / Uya cwañi kwa sikolo?

Use the bar graph to answer the questions. / Sebelisa tafule ye mwatasi kualaba lipuzo.

Getting to school / Kufita kwa sikolo

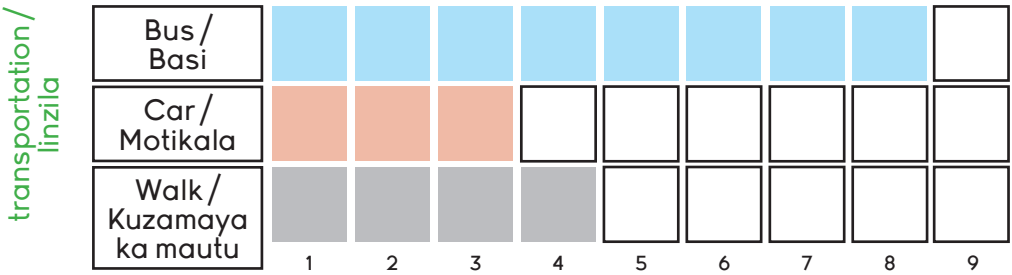

Number of children / Palo ya banana

1. How many children take the bus to school? / Kibabakai banana ba bazamaya ka basi kuya kwa sikolo? .....

2. How many children walk to school? / Kibabakai banana babazamaya ka mautu kuya kwa sikolo? .....

3. How many more children take the bus than a car? / Kipalo yekai ya banana ye zamaya ka basi, kufita ka limotikala? .....

4. How many children take the bus and drive in a car in total? / Kibabakai banana baba zamaya ka basi ni limotikala? .....

5. Which transportation method do children take the most? / Ki mufuta ufi wanzila osebeliswa ahulu kibanana? .....

6. Which transportation method do children take the least? / Ki mufuta ufi wanzila obasebelisa hanyinyani? .....

Copyright © Ministry of Education, Arts and Culture.
All rights reserved. No part of this specific publication may be reproduced without prior permission.

English Activity

4

Geometry: 2D Shapes

	Complete	Draw and colour the shape.
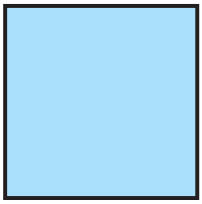	This 2D shape is a _____. It has _____corners. It has _____ sides.	
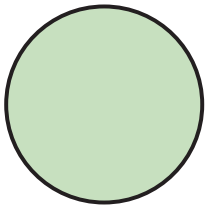	This 2D shape is a _____. It has _____corners. It has _____ sides.	
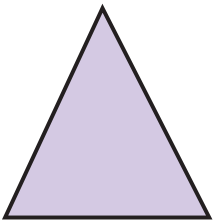	This 2D shape is a _____. It has _____corners. It has _____ sides.	
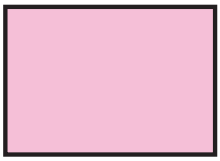	This 2D shape is a _____. It has _____corners. It has _____ sides.	

Ministry of Education, Arts and Culture

NAMIBIAN COMMUNITY TRUST

Copyright © Ministry of Education, Arts and Culture.
All rights reserved. No part of this specific publication may be reproduced without prior permission.

my Zone ONLINE SCHOOL

Length / Butelele

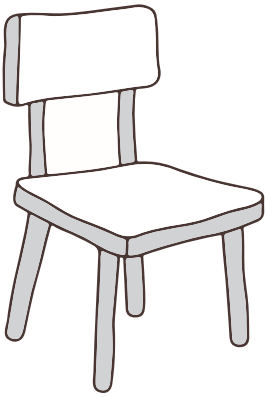

Use your hand spans to measure the following: /
Sebelisa lizoho lahao kupima ze tatama:

table / tafule -

.....

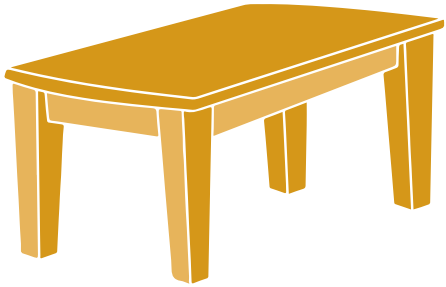

chair / sipula -

.....

book / buka -

.....

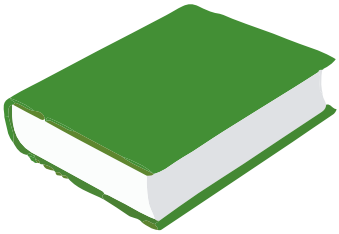

Use your footsteps to measure the following: /
Sebelisa liutu lahao kupima zetatama:

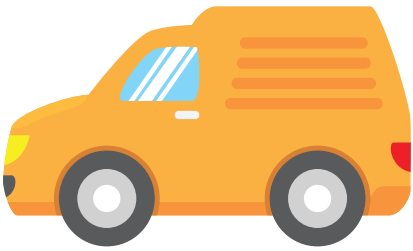

car / motikala -

.....

one side of your room /
neku yenwi ya malobalo -

.....

gate / munyako

.....

Copyright © Ministry of Education, Arts and Culture.
All rights reserved. No part of this specific publication may be reproduced without prior permission.

4

Reading comprehension / Kubala likande

Read the short passage and answer the questions.

My Friend
My friend's name is Ben. Ben is a great friend. He is five years old. Ben plays soccer. We have so much fun together!

1. What is my friend's name?

_____

2. How old is he?

_____

3.

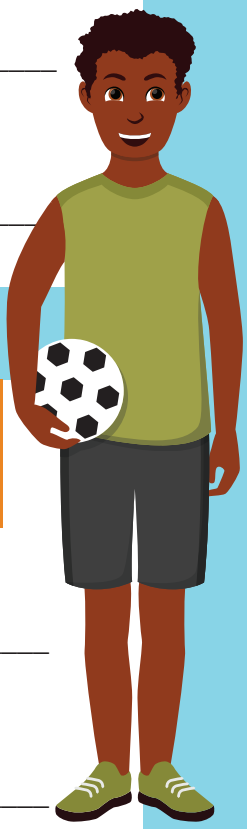

What does he play?

_____

Bala sifiha sesikus wani ni kualaba lipuzo:

Mulikana aka
Libizo la mulikana aka ki Beni. Beni ki mulikani yo munde. Una ni lilimo ze ketalizoho. Beni ubapala mbola ya mautu. Luna ni nako yende ahulu ni yena.

1. Libizo la mulikanaka kimañi?

_____

2. Una ni lilimo ze kai?

_____

3. Ubapala sikamañi?

_____

Copyright © Ministry of Education, Arts and Culture.
All rights reserved. No part of this specific publication may be reproduced without prior permission.

5

Is the following a statement or a question? / Zetatama ki bubali feela kapa puzo?

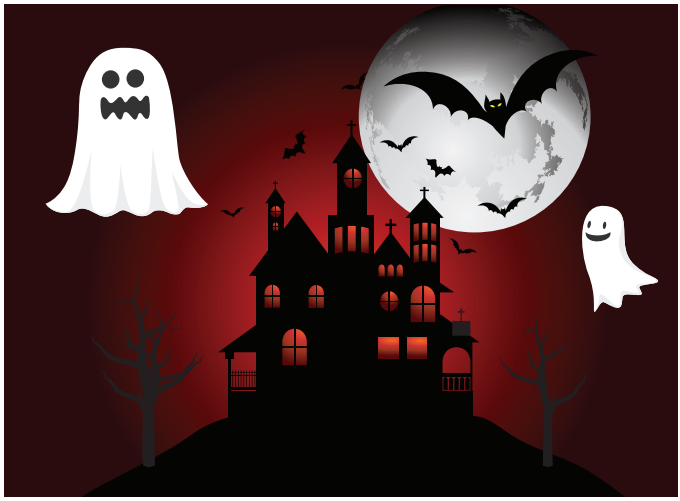

Read the sentences and say whether its a question or a statement.
Put a cross next to 'S' if its a statement and a cross next to 'Q' if its a question.

Bala mibamba ni kubulela kapa ki puzo kapa bubali feela. Bea sifapano fa bubali feela ni kubea sifapano sesiñwi mabapa ni 'Q'.

1. How many windows do you see / Ki mahaulo amakai obona.	S/B ☐	Q\P ☐
2. The ghost is white in colour / Silumba kisesi sweu ka mubala.	S/B ☐	Q\P ☐
3. The moon is shining bright / Kweli yabenya.	S/B ☐	Q\P ☐
4. Do you see the flying bats / Kana ubona tukapafwa totu fufa.	S/B ☐	Q\P ☐
5. The tree is behind the house / Kota iinzi kwa mulaho wan du.	S/B ☐	Q\P ☐
6. Can you see any leaves on the tree / Ubona matali kwa kota.	S/B ☐	Q\P ☐
7. The house looks very spooky / Ndu ibonahala ahulu kuba ni lilumba.	S/B ☐	Q\P ☐

Now go back and punctuate each of the sentences.
Add a '?' for all the questions and a '.' for all the statements. /

Copyright © Ministry of Education, Arts and Culture.
All rights reserved. No part of this specific publication may be reproduced without prior permission.

5

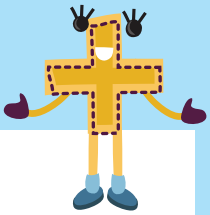

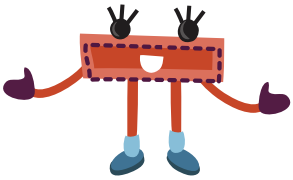

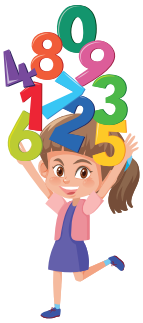

Complete the train sum. /
Taleleza mukoloko wa sitima.

Start here / Makalelo

2 | +2 | ☐ | +1 | ☐

↓

double / ikopanye

↓

halve / licika | ☐ | -3 | ☐ | +2 | ☐

↓

double / ikopanye

↓

☐ | halve / licika | ☐ | +1 | ☐

end here / licika la nombolo

Copyright © Ministry of Education, Arts and Culture.
All rights reserved. No part of this specific publication may be reproduced without prior permission.

Being safe / Kuba mwabuiketo

Vocabulary / Manzwi a zibo

Read the vocabulary words. / Bala manzwi a zibo.

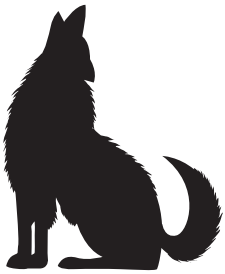

wolf / liakanyani

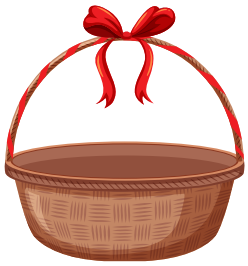

basket / sizuma

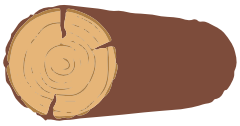

wood / siboloko sa kota

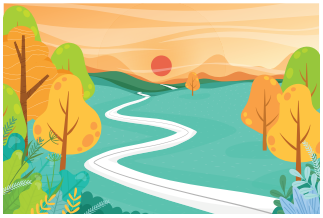

path / nzila

Fill in the missing letters

_____ol_____

b_____sk_____t

w_____ _____d

p_____th

n_____s _____

Taleleza litaku ze siyo

Ly_____ka_____ni

S_____zum_____

S_____bolok_____

Nzil_____

Search the vocabulary words.

b	a	s	k	e	t
i	k	w	o	o	d
p	a	t	h	m	o
s	w	o	l	f	r

Talima manzwi atata.

s	i	z	u	m	a	e	c	e	l
s	i	b	o	l	o	k	o	t	s
l	y	a	k	a	n	y	a	n	i
s	w	n	z	i	l	a	h	r	i

Copyright © Ministry of Education, Arts and Culture.
All rights reserved. No part of this specific publication may be reproduced without prior permission.

1

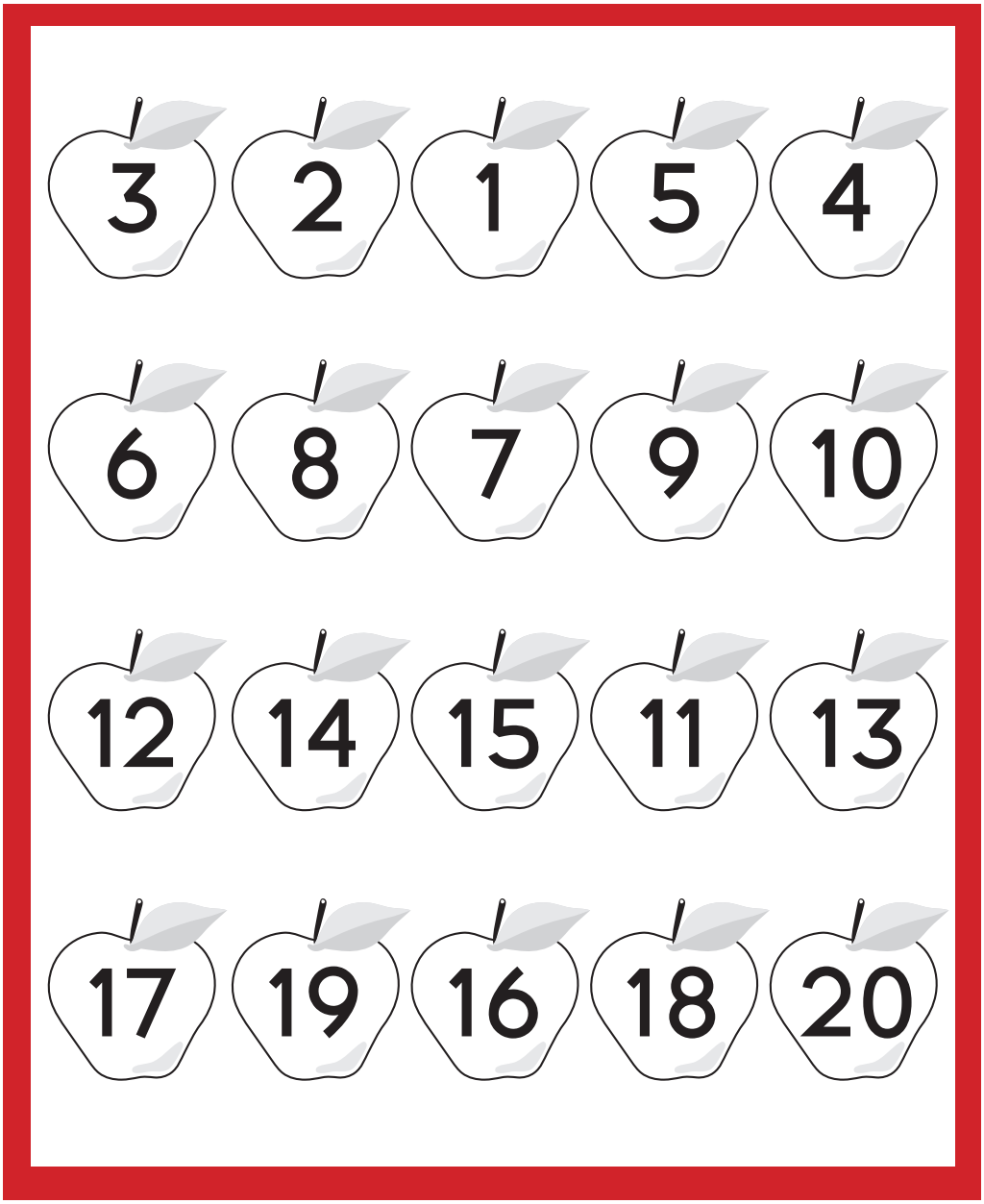

Odd and even numbers / Linombolo ze aluleha ka bubeli ni linombolo zesa alulehi ka bubeli.

Colour the appels with odd numbers red.
Colour the appels with even numbers green. /
Penda maapule ni linombolo ze aluleha ka bubeli ka mubala wo mufubelu.
Pend maapule ka linombolo zesa alulehi ka mubala wabutala.

Copyright © Ministry of Education, Arts and Culture.
All rights reserved. No part of this specific publication may be reproduced without prior permission.

Sight words / Manzwi a pono

Read: he she I am

Trace it:

he he

she she

I I

am am

Write it:

Bala: na yo kina

Utilese:

na na

yo yo

na na

kina kina

Ñola:

Find and circle the sight words:

at	I	he
she	my	is
am	the	on

Fumana ni kubeya mwasikwenda manzwi abubebe

kwa	na	yo
yena	saka	ki
kina	nto	fa

Copyright © Ministry of Education, Arts and Culture.
All rights reserved. No part of this specific publication may be reproduced without prior permission.

2

Number bonds / Linombolo zakukopanya

0 1 2 3 4 5 6 7 8 9 10

Fill in the missing numbers to make 10. /
Taleleza linombolo zesiyo kueza 10.

7 + ____ = 10 9 + ____ = 10 4 + ____ = 10

8 + ____ = 10 5 + ____ = 10 10 + ____ = 10

Fill in the missing facts. / Taleleza manzwi a siyo.
10 is 1 more than / 10 kiyetuna / kiyenyinyani

10 is _____ more than 7 10 ki ye _____ ku 7	10 is _____ more than 8 10 ki ye _____ ku 8
10 is _____ more than 5 10 ki ye _____ ku 5	10 is _____ more than 6 10 ki ye _____ ku 6
10 is _____ more than 3 10 ki ye _____ ku 3	10 is _____ more than 4 10 ki ye _____ ku 4
10 is _____ more than 1 10 ki ye _____ ku 1	10 is _____ more than 2 10 ki ye _____ ku 2

Join up the pair of numbers that add up to 10. /
Ungunanye linombolo zepeli kueza 10.

5	8	2	3	9
5	4	6	7	1

Ministry of Education, Arts and Culture
NAMIBIAN COMMUNITY TRUST
Copyright © Ministry of Education, Arts and Culture.
All rights reserved. No part of this specific publication may be reproduced without prior permission.
ONLINE SCHOOL

English Activity

2

Revise Phonics

Trace

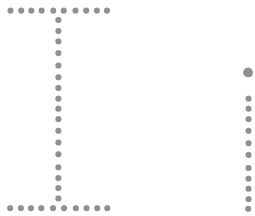

Draw a line from the circle to the images that begin with the letter i

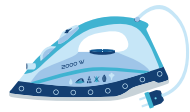

iron

Ii

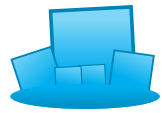

ice

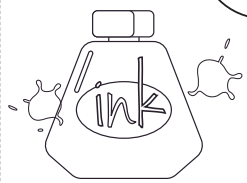

ink

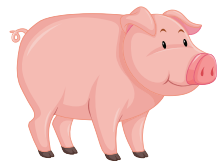

pig

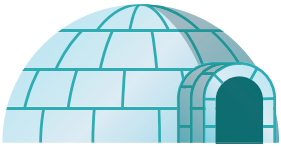

Circle the i's in the sentence.

Ida eats ice cream in an igloo.

Trace

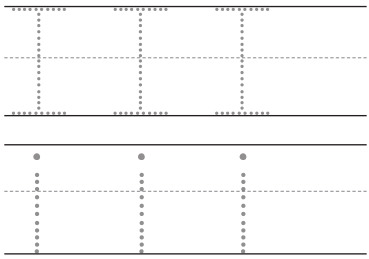

Trace and read the word.

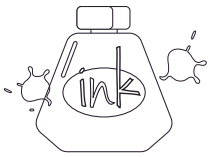

ink

ink

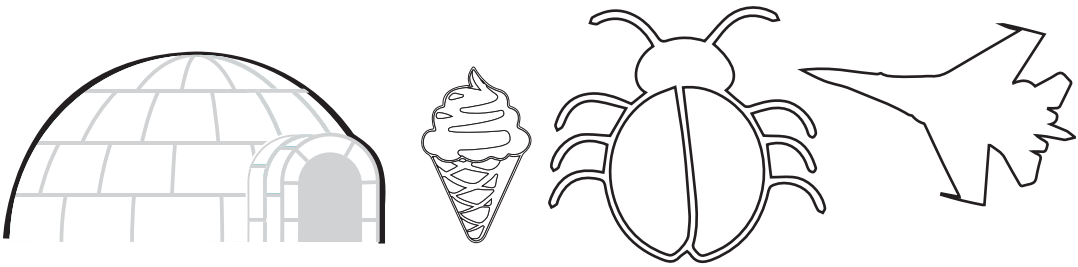

Colour the pictures that start with the letter 'i':

Viki 18

Sitopa 1

Copyright © Ministry of Education, Arts and Culture.
All rights reserved. No part of this specific publication may be reproduced without prior permission.

2

Number 18 / Nombolo ya bulishumi ni totuloba peli

Colour in / Upende nombolo yeo

18

Make 18 dots on the dice / Eza tudoti totuizi 18 mwa tuponkesi totuli fafasi

Clircle the word eighteen / Bea linzwi seventeen mwasikwenda

fourteen eighteen

fifteen

sixteen nineteen

Trace / Utilese

18 18 18

eighteen

Write / ñola

Colour in 18 triangles / Upende likwenda ze 18

Colour in 18 blocks / Upende tuponkisi totuinzi 18

Colour in the number 18 / Upende nombolo ya 18

18	19	18	17	18
20		12		16

Before and after 18 / Sapili ni ksamulaho

	18	

Copyright © Ministry of Education, Arts and Culture.
All rights reserved. No part of this specific publication may be reproduced without prior permission.

Phonics / Milumo

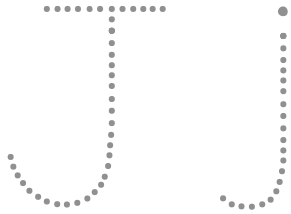

Trace / Utilese

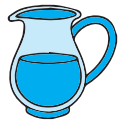

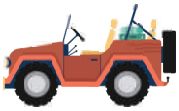

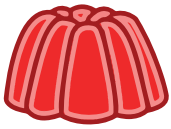

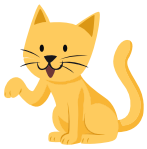

Draw a line from the circle to the images that begin with the letter 'j': / Swanisa mubamba kuzwa fasikwenda kuya kwa maswaniso akala ni taku ya 'J'

jug
mota

Jj

jeep
komoki
yetuna

jelly
jelii

cat
kaze

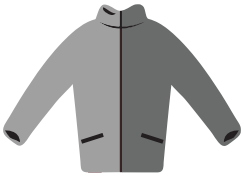

Circle the j's in the sentence. / Bea taku ya 'J' mwasikwenda mwa mubamba omwatasi.

Jack jogs with jewelery in his jacket. / Jaki umata inga tinile jansi yah ae ye buheha.

Trace/ Utilese

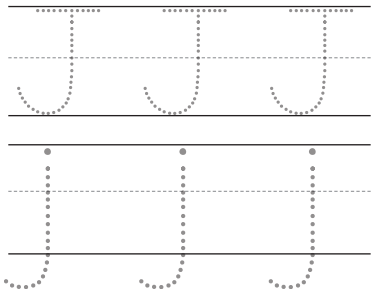

Trace and read the word. / Utilese ni kubala linzwi.

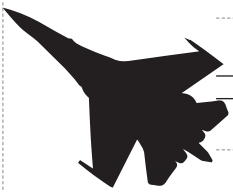

jet

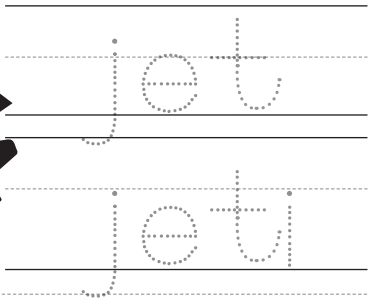

Colour the pictures that start with the letter 'j': / Penda maswaniso akala ni taku ya 'j'

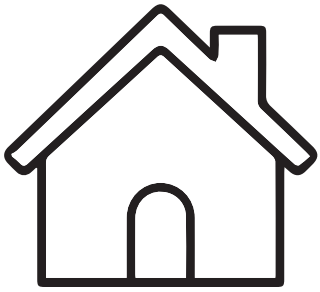

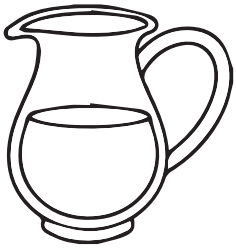

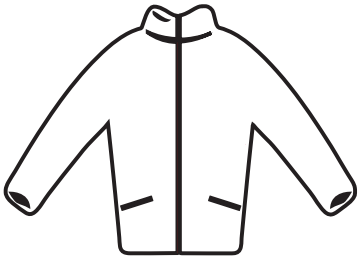

Viki 18

Sitopa 1

Copyright © Ministry of Education, Arts and Culture.
All rights reserved. No part of this specific publication may be reproduced without prior permission.

3

Mass: Balance and compare / Buima: Kulikanisa ni kubapanya

Colour the objects that are heavy. / Upende libyana zebukiti mwatasi.

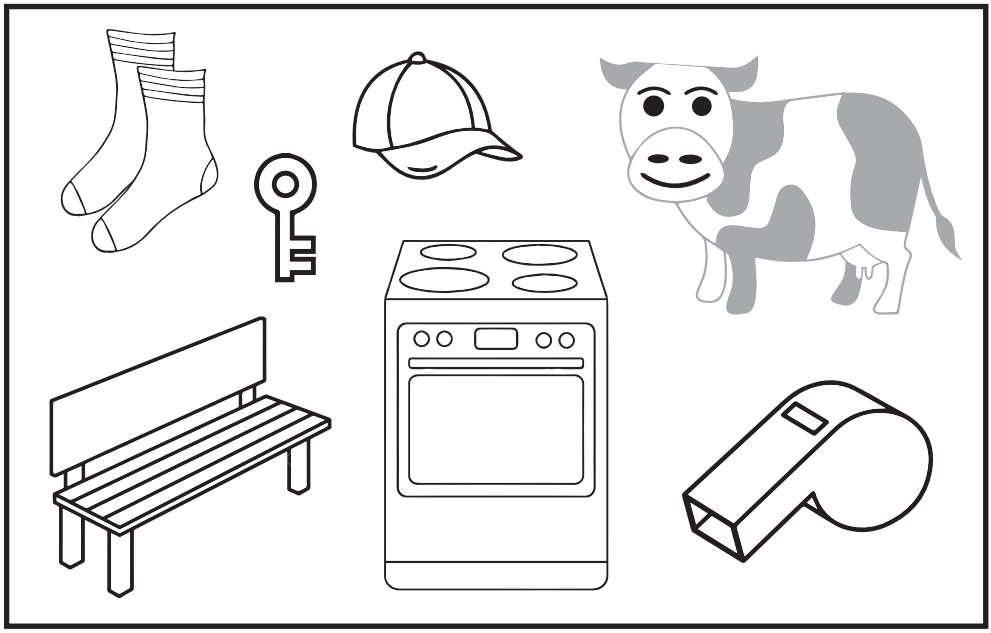

Colour the objects that are light. / Upende libyana zebubebe kuzeli mwatasi.

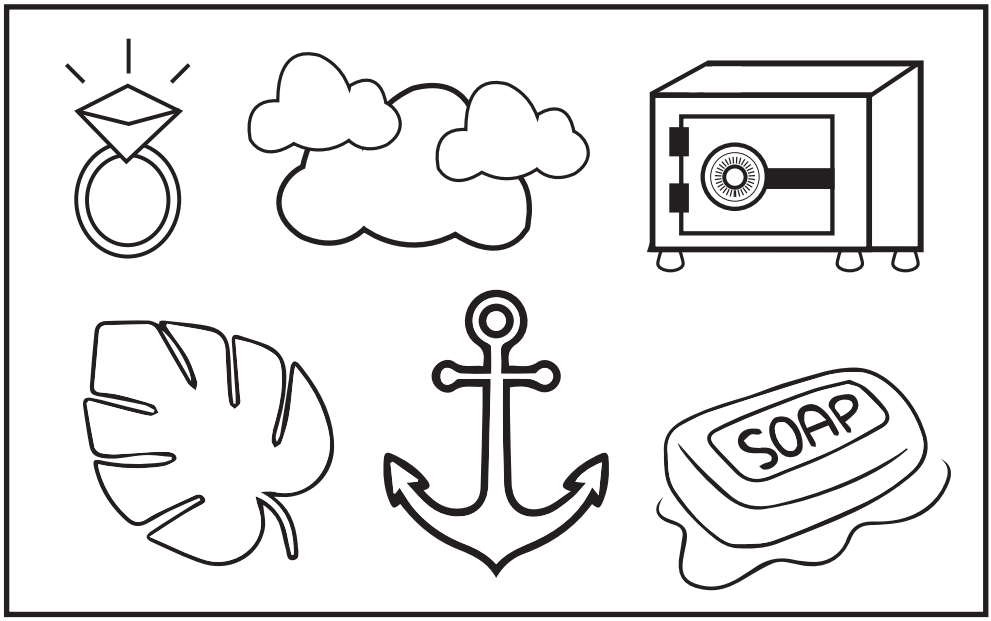

Copyright © Ministry of Education, Arts and Culture.
All rights reserved. No part of this specific publication may be reproduced without prior permission.

Days of the week / Mazazi a viki

Read and write the days of the week: / Ubale ni kuñola mazazi a viki:

Sunday / Lasunda	.....
Monday / Lamubulo	.....
Tuesday / Labubeli	.....
Wednesday / Labulalu	.....
Thursday / Labune	.....
Friday / La mukibelo	.....
Saturday / Lapelekelo	.....

1. What day is:

a) before Monday? ..... b) after Friday? ..... c) before Wednesday? .....

2. Count the letters in:

a) Tuesday: ..... b) Thursday: ..... c) Saturday: .....

---

1. Kilizazi mañi:

a) lelitaha pila Lamubulo? ..... b) kasamulaho La mukibelo? ..... c) sapila Labulalu? .....

2. Bala litaku zefumaneha mwa:

a) Labubeli: ..... b) Labune: ..... c) lapelekelo: .....

Copyright © Ministry of Education, Arts and Culture.
All rights reserved. No part of this specific publication may be reproduced without prior permission.

English Activity

4

Read the words in each pot.
Circle the words that rhyme:

ran

let can rub
bin fan pan dot
man fat tan
ton rut

log

bog hug hog
met dog jog pat
bit mop smog
bit fog

ted

bed wed run
hen cat jot led
fed tip wig
rug jog

pit

bug wit hit
bit pen jet
bat sit lap
run fit

Copyright © Ministry of Education, Arts and Culture.
All rights reserved. No part of this specific publication may be reproduced without prior permission.

3D shapes / Libupeho za 3D

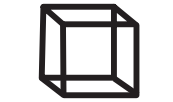

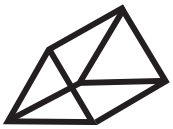

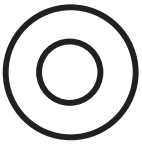

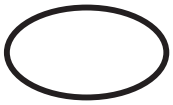

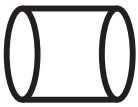

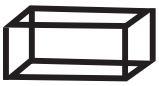

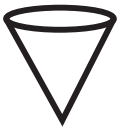

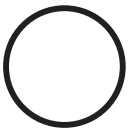

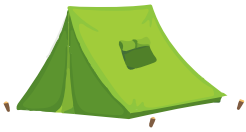

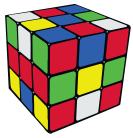

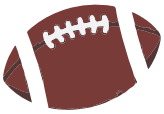

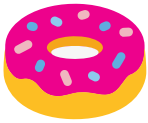

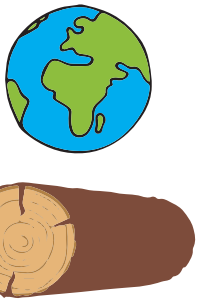

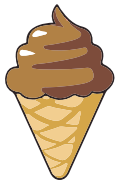

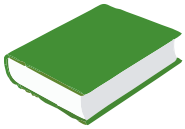

Match the shape with the correct objects. /
Ubapanye sibupeho ni siswaniso sa sibyana sesili kwa bulyo.

Viki 18

Sitopa 1

Copyright © Ministry of Education, Arts and Culture.
All rights reserved. No part of this specific publication may be reproduced without prior permission.

4

Plurals / Buñata

Write the plural forms of the given nouns. /

ñola buñata bwa mabizo afilwe

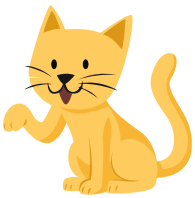
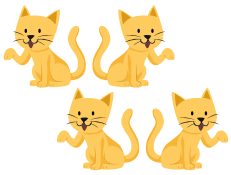

cat / kaze _____

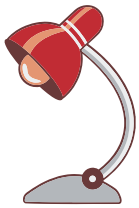
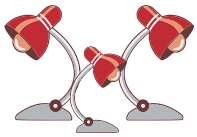

lamp / lambi _____

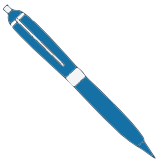
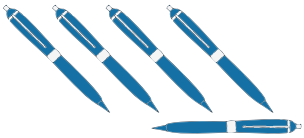

pen / siñoliso _____

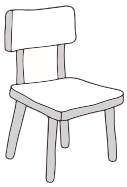
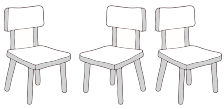

chair / sipula _____

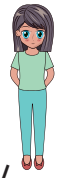
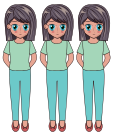

girl / musizani _____

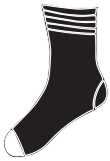
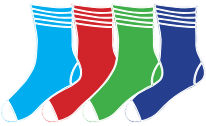

sock /sokisi _____

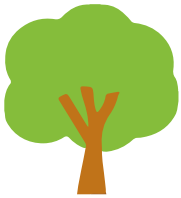
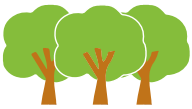

tree / kota _____

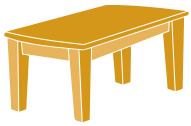
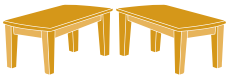

table / tafule _____

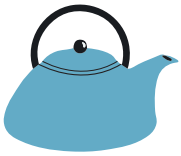
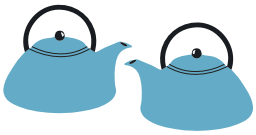

kettle / ketele _____

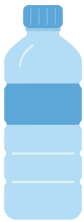
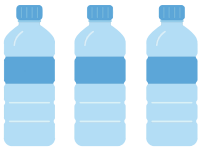

bottle / botela _____

Viki 18

Sitopa 1

Ministry of Education, Arts and Culture

NAMIBIAN COMMUNITY TRUST

Copyright © Ministry of Education, Arts and Culture.
All rights reserved. No part of this specific publication may be reproduced without prior permission.

my Zone ONLINE SCHOOL

5

Question words: Who, What and Where / Manzwi alipuzo: Kimañi, Kiñi ni Kakai.

Who? What? Where?
Molly went to a shop. She bought some clothes for herself.
The shop was in a mall.

Who went to the shop?
a) Molly b) Sam c) Mom

What did she buy?
a) car b) clothes c) snow

Where was the shop?
a) mall b) beach c) street

Kimañi? Kiñi? Kakai?
Namata uile kwa sintolo. Uitekezi litino. Sintolo nesi fumaeha fokukubukanezi lintolo.

Yaile kwa sintolo kimañi?
a) Samwele b) Namata c) Bome

Kiñi sa lekile?
a) litino b) motikala c) mezi akangezi

Kikakai kone siinzi sintoloinzi?
a) sibaka fokufumaneha litolo b) kwalikamba c) mwanzila

Write questions using the following words: /
Ñola lipuzo kakusebelisa manzwi alatelela:

What: / Kiñi: .....

.....

Where: /Kikaki: .....

.....

Copyright © Ministry of Education, Arts and Culture.
All rights reserved. No part of this specific publication may be reproduced without prior permission.

5

Problem Solving / Kutatulula butata

1.There are 10 pies. The wolf ate 7 pies. How many pies are left? / Kuna ni masikono alishumi. Nja seica a 7. Kusiezio masikono amakai?

.....

.....

2. I have 7 pens. Mother gives me 3 more pens. How many pens do I have altogether? / Nina ni liñoliso zesupa zesupa. Bome banifa amañwi hape amalalu. Kanti nina ni liñoliso zekai?

.....

.....

3. There are 8 birds sitting on a wire. 4 birds fly away. How many birds are left? / Kun ni linyunywani 8 fa muhala. 4 zafufa. Kusiezi linyunywani zekai famuhala?

.....

.....

4. Pam has 5 marbles. She win 3 more marbles. How many marbles does Pam have altogether? / Paloma una ni tucwe totu 5. A wina totuñwi totu 3. Kanti Paloma una ni macwe amakai?

.....

.....

Copyright © Ministry of Education, Arts and Culture.
All rights reserved. No part of this specific publication may be reproduced without prior permission.

Success begins with education

Parents will be able to visit the website and watch daily videos or they can subscribe to our Zoshy Telegram channel to receive daily videos. One can also download the PDF version of the book on the website. Also watch our daily show on Active Kids to watch your favourite lessons.

ONLINE

https://t.me/zoshyonline

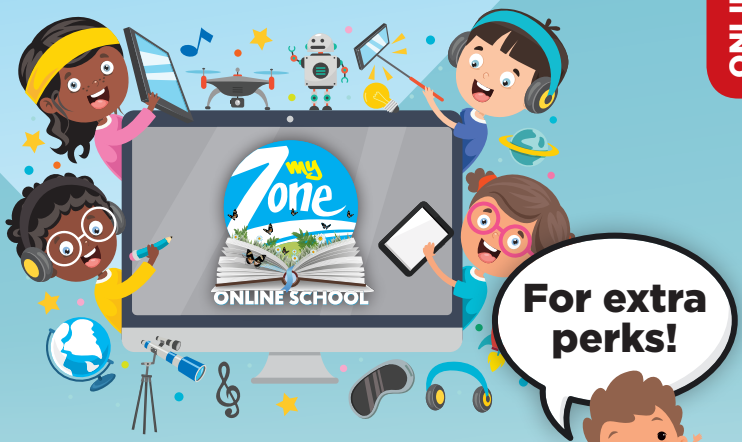

How does it work?

Register at zoshy

You can save your favourite lessons and find them easier

Easy peasy steps to follow

Step 1: Find us at www.zoshy.online or scan the QR code
Step 2: Find your grade and select the year
Step 3: Choose your language
Step 4: Choose the week you want to learn out of
Step 5: Choose lessons from what lessons there are
Step 6: Download booklet if you do not have it
Step 7: Watch and follow the teacher as she explains what to do in the book
Step 8: Follow us on Facebook (Zoshy & Active Kids) to never miss a video
Step 9: Subscribe to our Zoshy Telegram channel if you want to recieve daily updates

www.zoshy.online

In collaboration with the Ministry of Education, Arts and Culture

PRINT

1

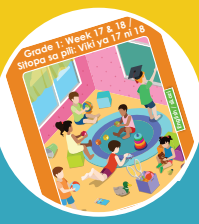

Turn the booklet to landscape.

2

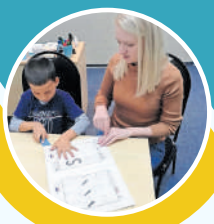

Take a ruler & tear the booklet at the top long fold.

3

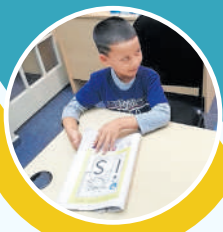

Fold the booklet in half.

4

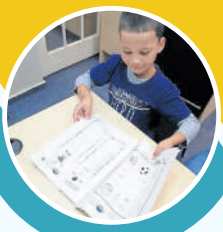

The learning journey can start.

STEPS
HOW TO TEAR & USE THE BOOKLET

Ministry of Education Arts and Culture

NAMIBIAN COMMUNITY TRUST

Capricorn Foundation

ONLINE SCHOOL

ACTIVE KIDS

www.namibiawetland.com

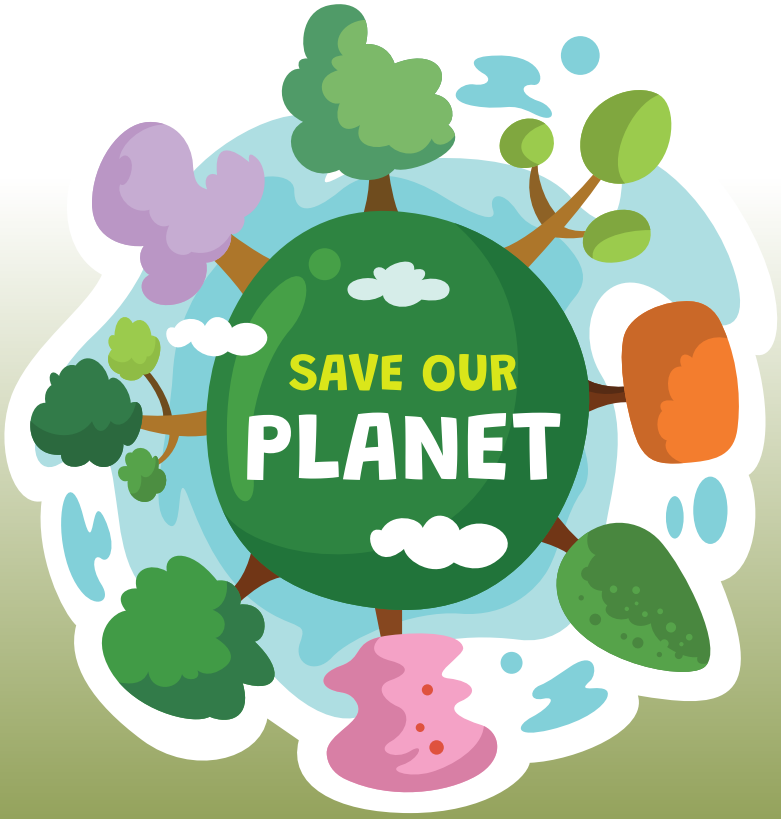

Keep the school and your village clean

Don't cut trees. Plant trees!

Don't kill wild animals

Reuse and Recycle

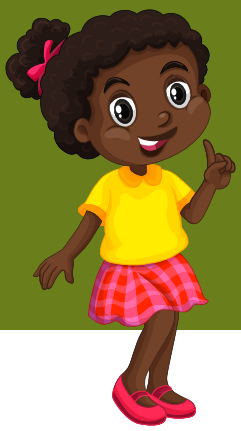

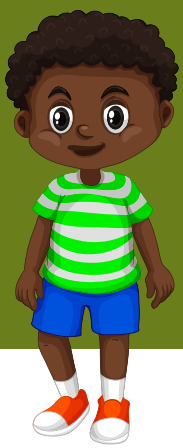

The Namibian Wetlands Route